Most Authentic

ANSWER KEY & SOLUTIONS of IIT-JEE (Advanced) 2018

Paper - 1

CatalyseR

Changing the world for betteR...

INDORE | AHMEDABAD | SURAT | VADODARA | NAGPUR | NASHIK | BHOPAL | GWALIOR

Winners always do it first.

Scroll down to view answers

(irrespective of question paper)

JEE (ADVANCED) – 2018
Held on 20.05.2018
(PAPER # 01 WITH SOLUTION)

PART-I : PHYSICS

1. The potential energy of a particle of mass m at a distance r from a fixed point O is given by V (r) = $kr^2/2$, where k is a positive constant of appropriate dimensions. This particle is moving in a circular orbit of radius R about the point O. If v is the speed of the particle and L is the magnitude of its angular momentum about O, which of the following statements is (are) true ?

(A) $v = \sqrt{\frac{k}{2m}}R$ (B) $v = \sqrt{\frac{k}{m}}R$ (C) $L = \sqrt{mk}R^2$ (D) $L = \sqrt{\frac{mk}{2}}R^2$

Ans. (B,C)

Sol.

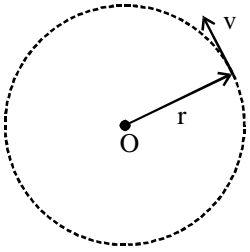

$V = \frac{kr^2}{2}$

F = – kr (towards centre) $\left[F = -\frac{dV}{dr}\right]$

At r = R,

$kR = \frac{mv^2}{R}$ [Centripetal force]

$v = \sqrt{\frac{kR^2}{m}} = \sqrt{\frac{k}{m}}R$

$L = m\sqrt{\frac{k}{m}}R^2$

2. Consider a body of mass 1.0 kg at rest at the origin at time t = 0. A force $\vec{F} = (\alpha t\hat{i} + \beta\hat{j})$ is applied on the body, where α = 1.0 Ns^{-1} and β = 1.0 N. The torque acting on the body about the origin at time t = 1.0 s is $\vec{\tau}$. Which of the following statements is (are) true?

(A) $|\vec{\tau}| = \frac{1}{3}Nm$

(B) The torque $\vec{\tau}$ is in the direction of the unit vector $+\hat{k}$

(C) The velocity of the body at t = 1 s is $\vec{v} = \frac{1}{2}(\hat{i} + 2\hat{j})ms^{-1}$

(D) The magnitude of displacement of the body at t = 1 s is $\frac{1}{6}m$

CatalyseR

Ans. **(A,C)**

Sol. $\vec{F} = (\alpha t)\hat{i} + \beta\hat{j}$ [At t = 0, v = 0, $\vec{r} = \vec{0}$]

$\alpha = 1,\ \beta = 1$

$\vec{F} = t\hat{i} + \hat{j}$

$m\frac{d\vec{v}}{dt} = t\hat{i} + \hat{j}$

On integrating

$m\vec{v} = \frac{t^2}{2}\hat{i} + t\hat{j}$ [m = 1kg]

$\frac{d\vec{r}}{dt} = \frac{t^2}{2}\hat{i} + t\hat{j}$ [$\vec{r} = \vec{0}$ at t = 0]

On integrating

$\vec{r} = \frac{t^3}{6}\hat{i} + \frac{t^2}{2}\hat{j}$

At t = 1 sec, $\vec{\tau} = (\vec{r} \times \vec{F}) = \left(\frac{1}{6}\hat{i} + \frac{1}{2}\hat{j}\right) \times (\hat{i} + \hat{j})$

$\vec{\tau} = -\frac{1}{3}\hat{k}$

$\vec{v} = \frac{t^2}{2}\hat{i} + t\hat{j}$

At t = 1 $\vec{v} = \left(\frac{1}{2}\hat{i} + \hat{j}\right) = \frac{1}{2}(\hat{i} + 2\hat{j})\,m/sec$

At t = 1 $\vec{s} = \vec{r}_1 - \vec{r}_0$

$= \left[\frac{1}{6}\hat{i} + \frac{1}{2}\hat{j}\right] - [\vec{0}]$

$\vec{s} = \frac{1}{6}\hat{i} + \frac{1}{2}\hat{j}$

$|\vec{s}| = \sqrt{\left(\frac{1}{6}\right)^2 + \left(\frac{1}{2}\right)^2} \Rightarrow \frac{\sqrt{10}}{6}\,m$

3. A uniform capillary tube of inner radius r is dipped vertically into a beaker filled with water. The water rises to a height h in the capillary tube above the water surface in the beaker. The surface tension of water is σ. The angle of contact between water and the wall of the capillary tube is θ. Ignore the mass of water in the meniscus. Which of the following statements is (are) true?

(A) For a given material of the capillary tube, h decreases with increase in r

(B) For a given material of the capillary tube, h is independent of σ.

(C) If this experiment is performed in a lift going up with a constant acceleration, then h decreases.,

(D) h is proportional to contact angle θ.

Ans. **(A,C)**

CatalyseR

Sol. $\frac{2\sigma}{R} = \rho g h$ [R → Radius of meniscus]

$h = \frac{2\sigma}{R\rho g}$ $R = \frac{r}{\cos\theta}$ [r → radius of capillary; θ → contact angle]

$h = \frac{2\sigma\cos\theta}{r\rho g}$

(A) For given material, θ → constant

$h \propto \frac{1}{r}$

(B) h depend on σ

(C) If lift is going up with constant acceleration,

$g_{eff} = (g + a)$

$h = \frac{2\sigma\cos\theta}{r\rho(g+a)}$ It means h decreases

(D) h is proportional to cos θ Not θ

4.

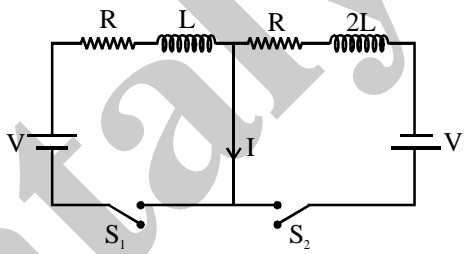

In the figure below, the switches S_1 and S_2 are closed simultaneously at t = 0 and a current starts to flow in the circuit. Both the batteries have the same magnitude of the electromotive force (emf) and the polarities are as indicated in the figure. Ignore mutual inductance between the inductors. The current I in the middle wire reaches its maximum magnitude I_{max} at time t = τ. Which of the following statement(s) is (are) true?

(A) $I_{max} = \frac{V}{2R}$ (B) $I_{max} = \frac{V}{4R}$ (C) $\tau = \frac{L}{R}\ell n2$ (D) $\tau = \frac{2L}{R}\ell n2$

Ans. (B,D)

Sol.

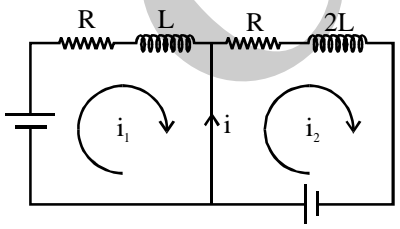

$i_{max} = (i_2 - i_1)_{max}$

$\Delta i = (i_2 - i_1) = \frac{V}{R}\left[1 - e^{-\left(\frac{R}{2L}\right)t}\right] - \frac{V}{R}\left[1 - e^{\left(-\frac{R}{L}\right)t}\right]$

$\frac{V}{R}\left[e^{-\left(\frac{R}{L}\right)t} - e^{-\left(\frac{R}{2L}\right)t}\right]$

For $(\Delta i)_{max}$ $\frac{d(\Delta i)}{dt} = 0$

CatalyseR

$$\frac{V}{R}\left[-\frac{R}{L}e^{-\left(\frac{R}{L}\right)t}-\left(-\frac{R}{2L}\right)e^{-\left(\frac{R}{2L}\right)t}\right]=0$$

$$e^{-\left(\frac{R}{L}\right)t}=\frac{1}{2}e^{-\left(\frac{R}{2L}\right)t}$$

$$e^{-\left(\frac{R}{2L}\right)t}=\frac{1}{2}$$

$$\left(\frac{R}{2L}\right)t=\ell n2$$

$t=\frac{2L}{R}\ell n2 \rightarrow$ time when i is maximum.

$$i_{max}=\frac{V}{R}\left[e^{-\frac{R}{L}\left(\frac{2L}{R}\ell n2\right)}-e^{-\left(\frac{R}{2L}\right)\left(\frac{2L}{R}\ell n2\right)}\right]$$

$$\left|i_{max}\right|=\frac{V}{R}\left|\left[\frac{1}{4}-\frac{1}{2}\right]\right|=\frac{1}{4}\frac{V}{R}$$

5. Two infinitely long straight wires lie in the xy-plane along the lines x = ±R. The wire located at x = +R carries a constant current I_1 and the wire located at x = –R carries a constant current I_2. A circular loop of radius R is suspended with its centre at (0, 0, $\sqrt{3}R$) and in a plane parallel to the xy-plane. This loop carries a constant current I in the clockwise direction as seen from above the loop. The current in the wire is taken to be positive if it is in the $+\hat{j}$ direction. Which of the following statements regarding the magnetic field $\vec{B}$ is (are) true ?

(A) If $I_1 = I_2$, then $\vec{B}$ cannot be equal to zero at the origin (0, 0, 0)

(B) If $I_1 > 0$ and $I_2 < 0$, then $\vec{B}$ can be equal to zero at the origin (0, 0, 0)

(C) If $I_1 < 0$ and $I_2 > 0$, then $\vec{B}$ can be equal to zero at the origin (0, 0, 0)

(D) If $I_1 = I_2$, then the z-component of the magnetic field at the centre of the loop is $\left(-\frac{\mu_0 I}{2R}\right)$

Ans. (A,B,D)

Sol.

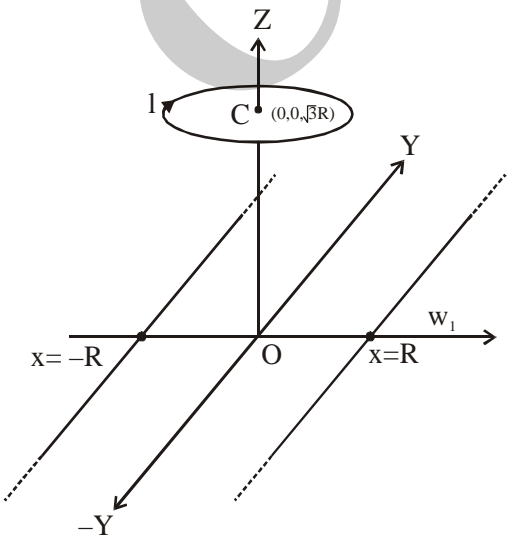

CatalyseR

(A) At origin, $\vec{B} = 0$ due to two wires if $I_1 = I_2$, hence $(\vec{B}_{net})$ at origin is equal to $\vec{B}$ due to ring, which is non-zero.

(B) If $I_1 > 0$ and $I_2 < 0$, $\vec{B}$ at origin due to wires will be along $+\hat{k}$ direction and $\vec{B}$ due to ring is along $-\hat{k}$ direction and hence $\vec{B}$ can be zero at origin.

(C) If $I_1 < 0$ and $I_2 > 0$, $\vec{B}$ at origin due to wires is along $-\hat{k}$ and also along $-\hat{k}$ due to ring, hence $\vec{B}$ cannot be zero.

(D)

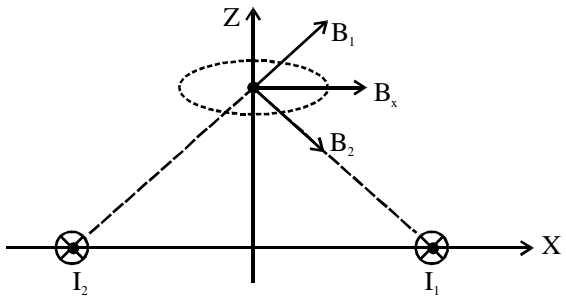

At centre of ring, $\vec{B}$ due to wires is along x-axis,

hence z-component is only because of ring which $\vec{B} = \frac{\mu_0 i}{2R}(-\hat{k})$

6.

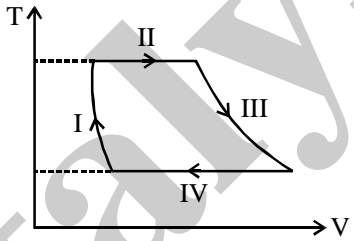

One mole of a monatomic ideal gas undergoes a cyclic process as shown in the figure (whre V is the volume and T is the temperature). Which of the statements below is (are) true ?

(A) Process I is an isochoric process

(B) In process II, gas absorbs heat

(C) In process IV, gas releases heat

(D) Processes I and II are not isobaric

Ans. (B,C,D)

Sol.

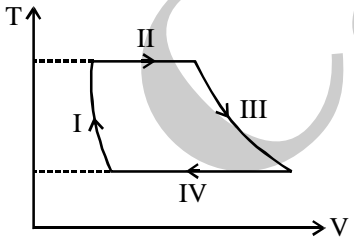

(A) Process-I is not isochoric, V is decreasing.

(B) Process-II is isothermal expansion

$\Delta U = 0$, $W > 0$

$\Delta Q > 0$

(C) Process-IV is isothermal compression,

$\Delta U = 0$, $W < 0$

$\Delta Q < 0$

(D) Process-I and III are NOT isobaric because in isobaric process $T \propto V$ hence isobaric T–V graph will be linear.

CatalyseR

7. Two vectors $\vec{A}$ and $\vec{B}$ are defined as $\vec{A} = a\hat{i}$ and $\vec{B} = a\left(\cos\omega t\hat{i} + \sin\omega t\hat{j}\right)$, whre a is a constant and $\omega = \pi/6$ rad s^{-1}. If $|\vec{A}+\vec{B}| = \sqrt{3}|\vec{A}-\vec{B}|$ at time t = τ for the first time, the value of τ, in seconds, is _____.

Ans. 2.00 sec

Sol.

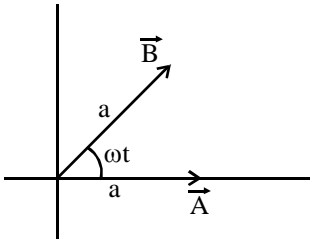

$$|\vec{A}+\vec{B}| = 2a\cos\frac{\omega t}{2}$$

$$|\vec{A}-\vec{B}| = 2a\sin\frac{\omega t}{2}$$

So $2a\cos\frac{\omega t}{2} = \sqrt{3}\left(2a\sin\frac{\omega t}{2}\right)$

$$\tan\frac{\omega t}{2} = \frac{1}{\sqrt{3}}$$

$$\frac{\omega t}{2} = \frac{\pi}{6} \Rightarrow \omega t = \frac{\pi}{3}$$

$\frac{\pi}{6}t = \frac{\pi}{3}$ t = 2.00 sec

8. Two men are walking along a horizontal straight line in the same direction. The man in front walks at a speed 1.0 ms^{-1} and the man behind walks at a speed 2.0 ms^{-1}. A third man is standing at a height 12 m above the same horizontal line such that all three men are in a vertical plane. The two walking men are blowing identical whistles which emit a sound of frequency 1430 Hz. The speed of sound in air is 330 ms^{-1}. At the instant, when the moving men are 10 m apart, the stationary man is equidistant from them. The frequency of beats in Hz, heard by the stationary man at this instant, is _____

Ans. 5.00 Hz

Sol.

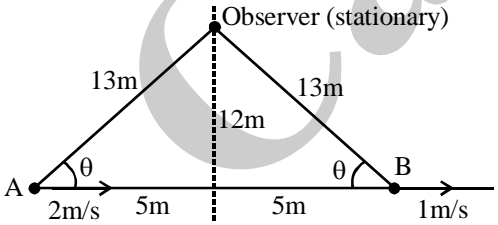

$$\cos\theta = \frac{5}{13}$$

$$f_A = 1430\left[\frac{330}{330-2\cos\theta}\right] = 1430\left[\frac{1}{1-\frac{2\cos\theta}{330}}\right] = 1430\left[1+\frac{2\cos\theta}{330}\right]$$ (By bionomial expansion)

$$f_B = 1430\left[\frac{330}{330+1\cos\theta}\right] = 1430\left[1-\frac{\cos\theta}{330}\right]$$

$$\Delta f = f_A - f_B = 1430\left[\frac{3\cos\theta}{330}\right] = 13\cos\theta$$

$$= 13\left(\frac{5}{13}\right) = 5.00\text{Hz}$$

CatalyseR

9. A ring and a disc are initially at rest, side by side, at the top of an inclined plane which makes an angle 60° with the horizontal. They start to roll without slipping at the same instant of time along the shortest path. If the time difference between their reaching the ground is $(2-\sqrt{3})/\sqrt{10}s$, then the height of the top of the inclined plane, in meters, is _____. Take g = 10 ms^{-2}.

Ans. 0.75m

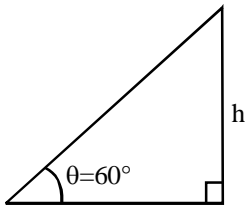

Sol. $a_c = \dfrac{g\sin\theta}{1+\dfrac{I_C}{MR^2}}$

$$a_{ring} = \frac{g\sin\theta}{2}$$

$$a_{disc} = \frac{2g\sin\theta}{3}$$

$$\frac{h}{\sin\theta} = \frac{1}{2}\left(\frac{g\sin\theta}{2}\right)t_1^2 \Rightarrow t_1 = \sqrt{\frac{4h}{g\sin^2\theta}} = \sqrt{\frac{16h}{3g}}$$

$$\frac{h}{\sin\theta} = \frac{1}{2}\left(\frac{2g\sin\theta}{3}\right)t_2^2 \Rightarrow t_2 = \sqrt{\frac{3h}{g\sin^2\theta}} = \sqrt{\frac{4h}{g}}$$

$$\Rightarrow \sqrt{\frac{16h}{3g}} - \sqrt{\frac{4h}{g}} = \frac{2-\sqrt{3}}{\sqrt{10}}$$

$$\sqrt{h}\left[\frac{4}{\sqrt{3}} - 2\right] = 2-\sqrt{3}$$

$$\sqrt{h} = \frac{(2-\sqrt{3})\sqrt{3}}{(4-2\sqrt{3})} = \frac{\sqrt{3}}{2} \Rightarrow h = \frac{3}{4} = 0.75m$$

10.

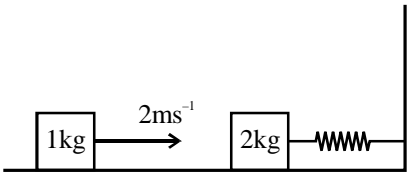

A spring-block system is resting on a frictionless floor as shown in the figure. The spring constant is 2.0 N m^{-1} and the mass of the block is 2.0 kg. Ignore the mass of the spring. Initially the spring is in an unstretched condition. Another block of mass 1.0 kg moving with a speed of 2.0 m s^{-1} collides elastically with the first block. The collision is such that the 2.0 kg block does not hit the wall. The distance, in metres, between the two blocks when the spring returns to its unstretched position for the first time after the collision is _____.

Ans. 2.09 m

CatalyseR

Sol. $T = 2\pi\sqrt{\frac{m}{k}} = 2\pi \sec$

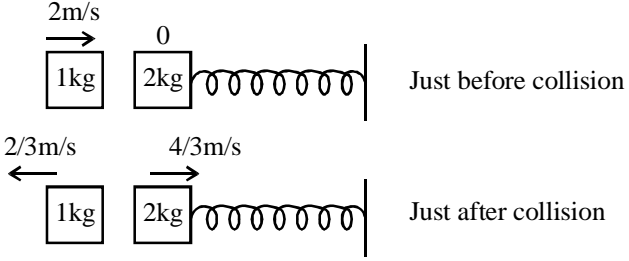

block returns to original position in $\frac{T}{2} = \pi \sec$

$d = \frac{2}{3}(\pi) = \frac{2}{3}(3.14) = 2.0933m$

d = 2.09 m

11.

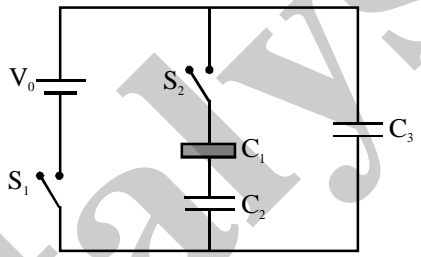

Three identical capacitors C_1, C_2 and C_3 have a capacitance of 1.0 μF each and they are uncharged initially. They are connected in a circuit as shown in the figure and C_1 is then filled completely with a dielectric material of relative permittivity $\in_r$. The cell electromotive force (emf) $V_0 = 8V$. First the switch S_1 is closed while the switch S_2 is kept open. When the capacitor C_3 is fully charged, S_1 is opened and S_2 is closed simultaneously. When all the capacitors reach equilibrium, the charge on C_3 is found to be 5μC. The value of $\in_r$.

Ans. 1.50

Sol.

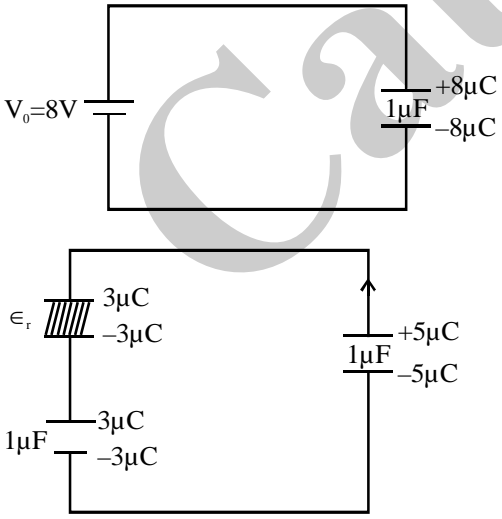

Applying loop rule

$\frac{5}{1} - \frac{3}{\in_r} - \frac{3}{1} = 0$ $\qquad$ $\frac{3}{\in_r} = 2$

$\in_r = 1.50$

CatalyseR

12.

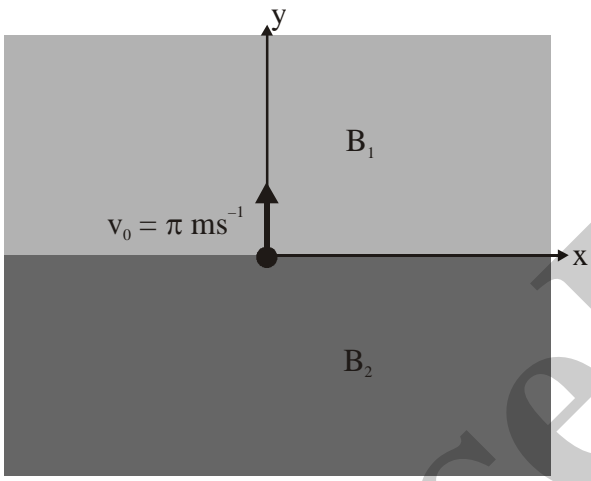

In the x-y-plane, the region y > 0 has a uniform magnetic field $B_1\hat{k}$ and the region y < 0 has a another uniform magnetic field $B_2\hat{k}$. A positively charged particle is projected from the origin along the positive y-axis with speed $v_0 = \pi ms^{-1}$ at t = 0, as shown in the figure. Neglect gravity in this problem. Let t = T be the time when the particle crosses the x-axis from below for the first time. If $B_2 = 4B_1$, the average speed of the particle, in ms^{-1}, along the x-axis in the time interval T is _____.

Ans. 2.00

Sol. (1) Average speed along x-axis

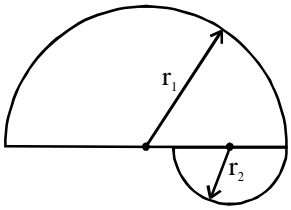

$$\langle v_x \rangle = \frac{\int |\vec{v}_x| dt}{\int dt} = \frac{d_1 + d_2}{t_1 + t_2}$$

(2) We have,

$$r_1 = \frac{mv}{qB_1}, r_2 = \frac{mv}{qB_2}$$

Since $B_1 = \frac{B_2}{4}$

$\therefore r_1 = 4r_2$

Time in $B_1 \Rightarrow \frac{\pi m}{qB_1} = t_1$

Time in $B_2 \Rightarrow \frac{\pi m}{qB_2} = t_2$

Total distance along x-axis $d_1 + d_2 = 2r_1 + 2r_2 = 2(r_1 + r_2) = 2(5r_2)$

Total time $T = t_1 + t_2 = 5t_2$

$\therefore$ Average speed $= \frac{10r_2}{5t_2} = 2\frac{mv}{qB_2} \times \frac{qB_2}{\pi m} = 2$

CatalyseR

13. Sunlight of intensity 1.3 kW m^{-2} is incident normally on a thin convex lens of focal length 20 cm. Ignore the energy loss of light due to the lens and assume that the lens aperture size is much smaller than its focal length. The average intensity of light, in kW m^{-2}, at a distance 22 cm from the lens on the other side is _____.

Ans. 130

Sol.

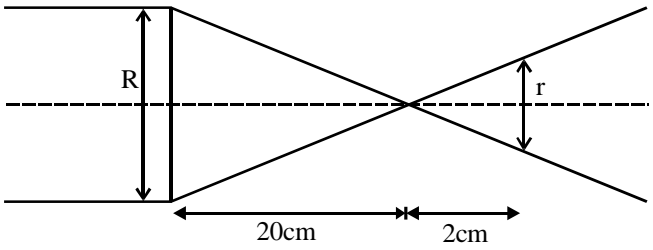

$$\frac{r}{R} = \frac{2}{20} = \frac{1}{10}$$

$\therefore$ Ratio of area = $\frac{1}{100}$

Let energy incident on lens be E.

$\therefore$ Given $\frac{E}{A} = 1.3$

So final, $\frac{E}{a} = ??$

E = A × 1.30

Also $\frac{a}{A} = \frac{1}{100}$

$\therefore$ Average intensity of light at 22 cm = $\frac{E}{a} = \frac{A \times 1.3}{a} = 100 \times 1.3 = 130 \text{kW/m}^2$

14.

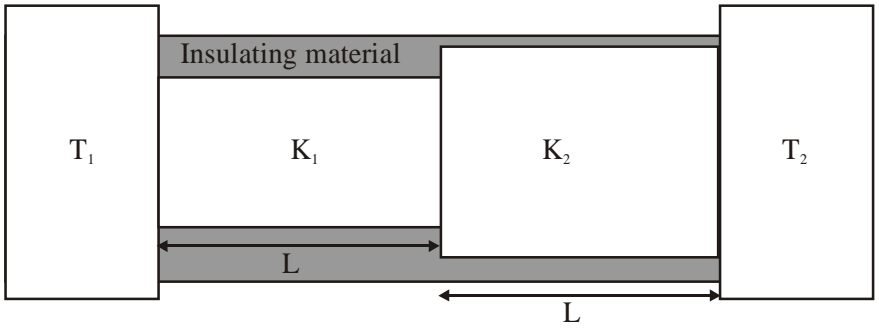

Two conducting cylinders of equal length but different radii are connected in series between two heat baths kept at temperatures T_1 = 300 K and T_2 = 100 K, as shown in the figure. The radius of the bigger cylinder is twice that of the smaller one and the thermal conductivities of the materials of the smaller and the larger cylinders are K_1 and K_2 respectively. If the temperature at the junction of the two cylinders in the steady state is 200 K, then K_1/K_2 = _____.

CatalyseR

Ans. 4.00

Sol.

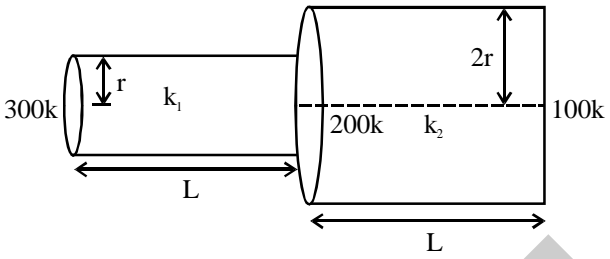

We have in steady state,

$$\left(\frac{200-300}{\frac{L}{k_1\pi r^2}}\right)+\left(\frac{200-100}{\frac{L}{k_2\pi(2r)^2}}\right)=0$$

$$\Rightarrow \frac{k_1\pi r^2\times 100}{L}=\frac{100k_2\pi\times 4r^2}{L}$$

$$\Rightarrow \frac{k_1}{k_2}=4$$

PARAGRAPH "X"

In electromagnetic theory, the electric and magnetic phenomena are related to each other. Therefore, the dimensions of electric and magnetic quantities must also be related to each other. In the questions below, [E] and [B] stand for dimensions of electric and magnetic fields respectively, while [$\in_0$] and [μ_0] stand for dimensions of the permittivity and permeability of free space respectively. [L] and [T] are dimensions of length and time respectively. All the quantities are given in SI units.

(There are two questions based on Paragraph "X", the question given below is one of them)

CatalyseR

15. The relation between [E] and [B] is :-

(A) $[E] = [B][L][T]$ (B) $[E] = [B][L]^{-1}[T]$ (C) $[E] = [B][L][T]^{-1}$ (D) $[E] = [B][L]^{-1}[T]^{-1}$

Ans. (C)

Sol. We have $\frac{E}{C} = B$

$\therefore [B] = \frac{[E]}{[C]} = [E]L^{-1}T^{1}$

$\Rightarrow [E] = [B]\,[L][T^{-1}]$

PARAGRAPH "X"

In electromagnetic theory, the electric and magnetic phenomena are related to each other. Therefore, the dimensions of electric and magnetic quantities must also be related to each other. In the questions below, [E] and [B] stand for dimensions of electric and magnetic fields respectively, while $[\in_0]$ and $[\mu_0]$ stand for dimensions of the permittivity and permeability of free space respectively. [L] and [T] are dimensions of length and time respectively. All the quantities are given in SI units.

(There are two questions based on Paragraph "X", the question given below is one of them)

16. The relation between $[\in_0]$ and $[\mu_0]$ is :-

(A) $[\mu_0] = [\in_0][L]^2[T]^{-2}$ (B) $[\mu_0] = [\in_0][L]^{-2}[T]^2$

(C) $[\mu_0] = [\in_0]^{-1}[L]^2[T]^{-2}$ (D) $[\mu_0] = [\in_0]^{-1}[L]^{-2}[T]^2$

Ans. (D)

Sol. We have,

$$C = \frac{1}{\sqrt{\mu_0 \in_0}}$$

$$\therefore [C^2] = \left[\frac{1}{\mu_0 \in_0}\right]$$

$$\Rightarrow L^2T^{-2} = \frac{1}{[\mu_0][\in_0]}$$

$\Rightarrow [\mu_0] = [\in_0]^{-1}[L]^{-2}[T]^2$

PARAGRAPH "A"

If the measurement errors in all the independent quantities are known, then it is possible to determine the error in any dependent quantity. This is done by the use of series expansion and truncating the expansion at the first power of the error. For example, consider the relation z = x/y. If the errors in x, y and z are Δx, Δy and Δz, respectively, then

CatalyseR

$$z \pm \Delta z = \frac{x \pm \Delta x}{y \pm \Delta y} = \frac{x}{y}\left(1 \pm \frac{\Delta x}{x}\right)\left(1 \pm \frac{\Delta y}{y}\right)^{-1}.$$

The series expansion for $\left(1 \pm \frac{\Delta y}{y}\right)^{-1}$, to first power in Δy/y, is $1 \mp (\Delta y / y)$. The relative errors in independent variables are always added. So the error in z will be

$$\Delta z = z\left(\frac{\Delta x}{x} + \frac{\Delta y}{y}\right).$$

The above derivation makes the assumption that $\frac{\Delta x}{x} << 1, \frac{\Delta y}{y} << 1$. Therefore, the higher powers of these quantities are neglected.

(There are two questions based on Paragraph "A", the question given below is one of them)

17. Consider the ratio $r = \frac{(1-a)}{(1+a)}$ to be determined by measuring a dimensionless quantity a. If the error in the measurement of a is Δa(Δa/a << 1), then what is the error Δr in determining r ?

(A) $\frac{\Delta a}{(1+a)^2}$ (B) $\frac{2\Delta a}{(1+a)^2}$ (C) $\frac{2\Delta a}{(1-a^2)}$ (D) $\frac{2a\Delta a}{(1-a^2)}$

Ans. (B)

Sol. $r = \left(\frac{1-a}{1+a}\right)$

$$\frac{\Delta r}{r} = \frac{\Delta(1-a)}{(1-a)} + \frac{\Delta(1+a)}{(1+a)}$$

$$= \frac{\Delta a}{(1-a)} + \frac{\Delta a}{(1+a)}$$

$$= \frac{\Delta a(1+a+1-a)}{(1-a)(1+a)}$$

$$\therefore \Delta r = \frac{2\Delta a}{(1-a)(1+a)}\frac{(1-a)}{(1+a)} = \frac{2\Delta a}{(1+a)^2}$$

CatalyseR

PARAGRAPH "A"

If the measurement errors in all the independent quantities are known, then it is possible to determine the error in any dependent quantity. This is done by the use of series expansion and truncating the expansion at the first power of the error. For example, consider the relation z = x/y. If the errors in x, y and z are Δx, Δy and Δz, respectively, then

$$z \pm \Delta z = \frac{x \pm \Delta x}{y \pm \Delta y} = \frac{x}{y}\left(1 \pm \frac{\Delta x}{x}\right)\left(1 \pm \frac{\Delta y}{y}\right)^{-1}.$$

The series expansion for $\left(1 \pm \frac{\Delta y}{y}\right)^{-1}$, to first power in Δy/y, is $1 \mp (\Delta y / y)$. The relative errors in independent variables are always added. So the error in z will be

$$\Delta z = z\left(\frac{\Delta x}{x} + \frac{\Delta y}{y}\right).$$

The above derivation makes the assumption that $\frac{\Delta x}{x} << 1, \frac{\Delta y}{y} << 1$. Therefore, the higher powers of these quantities are neglected.

(There are two questions based on Paragraph "A", the question given below is one of them)

18. In an experiment the initial number of radioactive nuclei is 3000. It is found that 1000 ± 40 nuclei decayed in the first 1.0 s. For $|x| << 1$, In (1 + x) = x up to first power in x. The error Δλ, in the determination of the decay constant λ, in s^{-1}, is :-

(A) 0.04 (B) 0.03 (C) 0.02 (D) 0.01

Ans. (C)

Sol. $N = N_0 e^{-\lambda t}$

$\ell nN = \ell nN_0 - \lambda t$

$$\frac{dN}{N} = -d\lambda t$$

Converting to error,

$$\frac{\Delta N}{N} = \Delta\lambda t$$

$\therefore \Delta\lambda = \frac{40}{2000 \times L} = 0.02$ (N is number of nuclei left undecayed)

CatalyseR

PART-II : CHEMISTRY

1. The compound(s) which generate(s) N_2 gas upon thermal decomposition below 300°C is (are)

(A) NH_4NO_3 (B) $(NH_4)_2Cr_2O_7$ (C) $Ba(N_3)_2$ (D) Mg_3N_2

Ans. (B,C)

Sol. (A) $NH_4NO_3 \xrightarrow[\text{below 300°C}]{\Delta} N_2O + 2H_2O$

(B) $(NH_4)_2Cr_2O_7 \xrightarrow{\Delta} N_2 + Cr_2O_3 + 4H_2O$

(C) $Ba(N_3)_2 \xrightarrow{\Delta} Ba + 3N_2$

(D) Mg_3N_2 (it does not decompose into N_2)

2. The correct statement(s) regarding the binary transition metal carbonyl compounds is (are)

(Atomic numbers : Fe = 26, Ni = 28)

(A) Total number of valence shell electrons at metal centre in $Fe(CO)_5$ or $Ni(CO)_4$ is 16

(B) These are predominantly low spin in nature

(C) Metal - carbon bond strengthens when the oxidation state of the metal is lowered

(D) The carbonyl C–O bond weakens when the oxidation state of the metal is increased

Ans. (B,C)

Sol. (A) $[Fe(CO_5)]$ & $[Ni(CO)_4]$ complexes have 18-electrons in their valence shell.

(B) Carbonyl complexes are predominantly low spin complexes due to strong ligand field.

(C) As electron density increases on metals (with lowering oxidation state on metals), the extent of synergic bonding increases. Hence M–C bond strength increases

(D) While positive charge on metals increases and the extent of synergic bond decreases and hence C–O bond becomes stronger.

3. Based on the compounds of group 15 elements , the correct statement(s) is (are)

(A) Bi_2O_5 is more basic than N_2O_5

(B) NF_3 is more covalent than BiF_3

(C) PH_3 boils at lower temperature than NH_3

(D) The N–N single bond is stronger than the P–P single bond

Ans. (A,B,C)

Sol. (A) Bi_2O_5 is metallic oxide but N_2O_5 is non metallic oxide therefore Bi_2O_5 is basic but N_2O_5 is acidic.

(B) In NF_3 , N and F are non metals but BiF_3 , Bi is metal but F is non metal therefore NF_3 is more covalent than BiF_3.

(C) In PH_3 hydrogen bonding is absent but in NH_3 hydrogen bonding is present therefore PH_3 boils at lower temperature than NH_3.

(D) Due to small size in N–N single bond l.p. – l.p. repulsion is more than P–P single bond therefore N–N single bond is weaker than the P–P single bond.

CatalyseR

4.

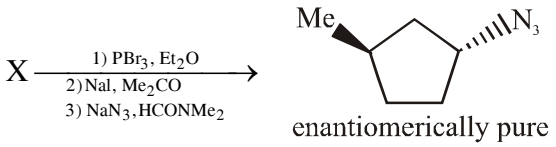

In the following reaction sequence, the correct structure(s) of X is (are)

(A) 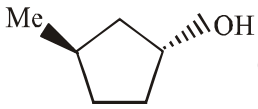

(B) 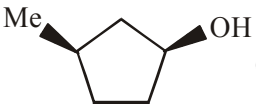

(C) 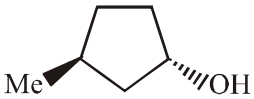

(D) 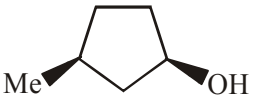

Ans. (B)

Sol. X $\xrightarrow[\substack{(2)NaI,\ Me_2C=O \\ (3)NaN_3,\ HCONMe_2}]{(1)PBr_3Et_2O}$ 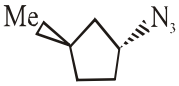

all the three reaction are S_{N^2} so X is 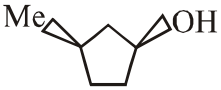

5. The reaction(s) leading to the formation of 1,3,5-trimethylbenzene is (are)

(A) 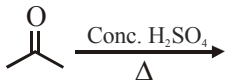

(B) 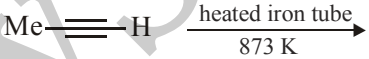

(C) 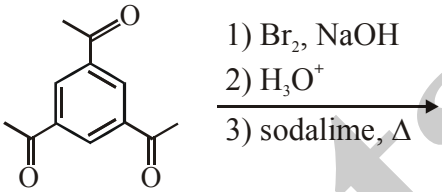

(D) 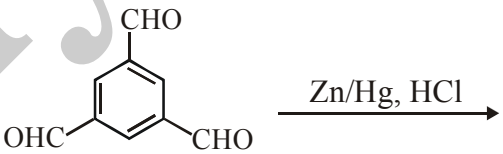

Ans. (A,B,D)

Sol. (A) 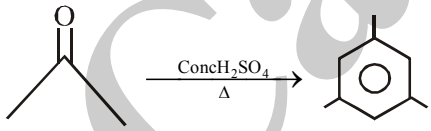

(B) 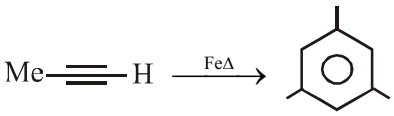

(C) 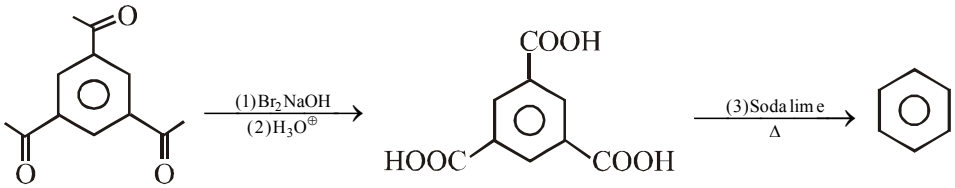

(D) 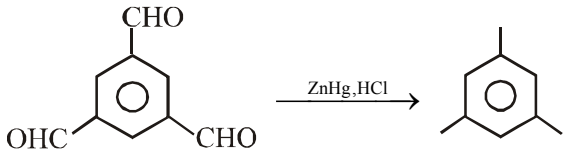

CatalyseR

6.

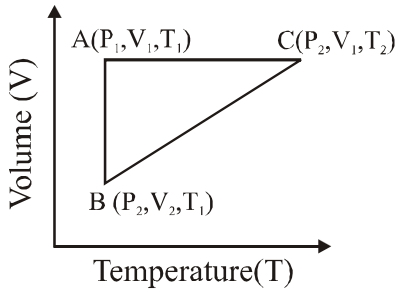

A reversible cyclic process for an ideal gas is shown below. Here, P , V and T are pressure , volume and temperature , respectively. The thermodynamic parameters q, w, H and U are heat, work, enthalpy and internal energy, respectively.

The correct option(s) is (are)

(A) $q_{AC} = \Delta U_{BC}$ and $w_{AB} = P_2 (V_2 - V_1)$

(B) $w_{BC} = P_2 (V_2 - V_1)$ and $q_{BC} = \Delta H_{AC}$

(C) $\Delta H_{CA} < \Delta U_{CA}$ and $q_{AC} = \Delta U_{BC}$

(D) $q_{BC} = \Delta H_{AC}$ and $\Delta H_{CA} > \Delta U_{CA}$

Ans. (B,C)

Sol. AC $\rightarrow$ Isochoric

AB $\rightarrow$ Isothermal

BC $\rightarrow$ Isobaric

$q_{AC} = \Delta U_{BC} = nC_V (T_2 - T_1)$

$W_{AB} = nRT_1 \ln\left(\frac{V_2}{V_1}\right)$ A (wrong)

$q_{BC} = \Delta H_{AC} = nC_P (T_2 - T_1)$

$W_{BC} = - P_2(V_1 - V_2)$ B (correct)

$nC_P (T_1 - T_2) < nC_V(T_1 - T_2)$ C (correct)

$\Delta H_{CA} < \Delta U_{CA}$

D (wrong)

CatalyseR

7. Among the species given below, the total number of diamagnetic species is____.

H atom, NO_2 monomer, O_2^- (superoxide), dimeric sulphur in vapour phase,

Mn_3O_4, $(NH_4)_2[FeCl_4]$, $(NH_4)_2[NiCl_4]$, K_2MnO_4, K_2CrO_4

Ans. (1)

Sol.

* H-atom = $\boxed{1}$ ($1s^1$) — Paramagnetic

* NO_2 = 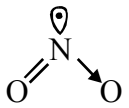 odd electron species — Paramagnetic

* O_2^- (superoxide) = One unpaired electrons in π^* M.O. — Paramagnetic

* S_2 (in vapour phase) = same as O_2, two unpaired e^-s are present in π^* M.O. — Paramagnetic

* $Mn_3O_4 = 2\overset{+2}{Mn}O \,.\, \overset{+4}{Mn}O_2$ — Paramagnetic

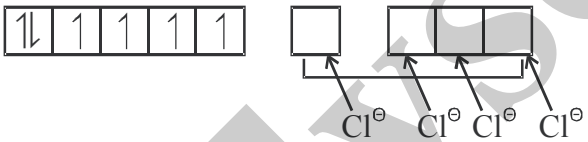

* $(NH_4)_2[FeCl_4]$ = $Fe^{+2} = 3d^6\ 4s^0$

sp^3- hybridisation — Paramagnetic

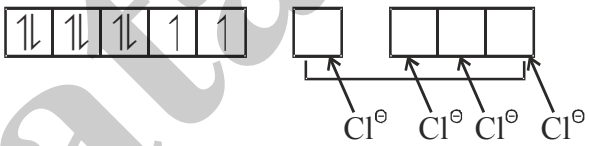

* $(NH_4)_2\ [NiCl_4]$ = $Ni = 3d^8\ 4s^2$

$Ni^{+2} = 3d^8\ 4s^0$

sp^3 - hybridisation — Paramagnetic

* K_2MnO_4 = 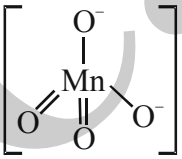 , Mn^{+6} = [Ar] $3d^1$ — Paramagnetic

* K_2CrO_4 = 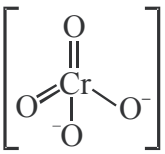 , Cr^{+6} = [Ar] $3d^0$ — Diamagnetic

CatalyseR

8. The ammonia prepared by treating ammonium sulphate with calcium hydroxide is completely used by $NiCl_2.6H_2O$ to form a stable coordination compound. Assume that both the reactions are 100% complete. If 1584 g of ammonium sulphate and 952g of $NiCl_2.6H_2O$ are used in the preparation, the combined weight (in grams) of gypsum and the nickel-ammonia coordination compound thus produced is___.

(Atomic weights in g mol^{-1}: H = 1, N = 14, O = 16, S = 32, Cl = 35.5, Ca = 40, Ni = 59)

Ans. (2992)

$$\underset{\substack{1584g \\ =12\ mol}}{(NH_4)_2SO_4} + Ca(OH)_2 \rightarrow \underset{\substack{gypsum\ (M=172) \\ 12\ mol}}{CaSO_4.2H_2O} + \underset{24\,mole}{2NH_3}$$

$$\underset{952g = 4\ mol}{NiCl_2 \cdot 6H_2O} + \underset{24\,mol}{6NH_3} \rightarrow \underset{\substack{(M=232) \\ 4\ mol}}{\left[Ni(NH_3)_6\right]Cl_2} + 6H_2O$$

Total mass = 12 × 172 + 4 × 232 = 2992 g

9. Consider an ionic solid MX with NaCl structure. Construct a new structure (Z) whose unit cell is constructed from the unit cell of MX following the sequential instructions given below. Neglect the charge balance.

(i) Remove all the anions (X) except the central one

(ii) Replace all the face centered cations (M) by anions (X)

(iii) Remove all the corner cations (M)

(iv) Replace the central anion (X) with cation (M)

The value of $\left(\frac{\text{number of anions}}{\text{number of cations}}\right)$ in Z is____.

Ans. (3)

Sol. $X^{\ominus} \Rightarrow$ O.V.

$M^{+} \Rightarrow$ FCC

	M^+	X^-
(i)	4	1
(ii)	4–3	3+1
(iii)	4 – 3 – 1	3+1
(iv)	1	3

$$Z = \frac{3}{1} = 3$$

CatalyseR

10. For the electrochemical cell,

$$Mg(s)|Mg^{2+}(aq, 1M)||Cu^{2+}(aq, 1M) | Cu(s)$$

the standard emf of the cell is 2.70 V at 300 K. When the concentration of Mg^{2+} is changed to x M, the cell potential changes to 2.67 V at 300 K. The value of x is____.

(given, $\frac{F}{R} = 11500\ KV^{-1}$, where F is the Faraday constant and R is the gas constant, ln(10) = 2.30)

Ans. (10)

Sol. $Mg(s) + Cu^{2+}(aq) \longrightarrow Mg^{2+}(aq) + Cu(s)$

$E^\circ_{Cell} = 2.70$ $\quad E_{Cell} = 2.67$ $\quad Mg^{2+} = x\ M$

$Cu^{2+} = 1\ M$

$$E_{Cell} = E^\circ_{Cell} - \frac{RT}{nF}\ln x$$

$$2.67 = 2.70 - \frac{RT}{2F}\ln x$$

$$-0.03 = -\frac{R \times 300}{2F} \times \ln x$$

$$\ln x = \frac{0.03 \times 2}{300} \times \frac{F}{R}$$

$$= \frac{0.03 \times 2 \times 11500}{300 \times 1}$$

$\ln x = 2.30 = \ln(10)$

$x = 10$

11.

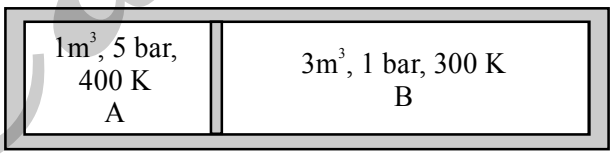

Figure 1

A closed tank has two compartments A and B, both filled with oxygen (assumed to be ideal gas). The partition separating the two compartments is fixed and is a perfect heat insulator (Figure 1). If the old partition is replaced by a new partition which can slide and conduct heat but does NOT allow the gas to leak across (Figure 2), the volume (in m^3) of the compartment A after the system attains equilibrium is____.

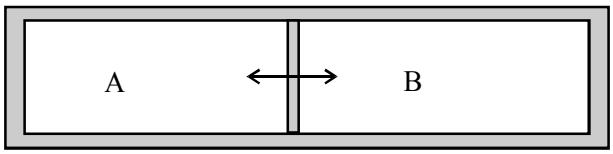

Figure 2

Ans. (2.22)

CatalyseR

Sol. $P_1 = 5$ $\quad$ $P_2 = 1$

$v_1 = 1$ $\quad$ $v_2 = 3$

$T_1 = 400$ $\quad$ $T_2 = 300$

$n_1 = \frac{5}{400R}$ $\quad$ $n_2 = \frac{3}{300R}$

Let volume be (v + x) $\quad$ v = (3–x) $\quad$ 15 – 5x = 4 + 4x

$$\frac{P_A}{T_A} = \frac{P_B}{T_B}$$

$$\Rightarrow \frac{n_{b_1} \times R}{v_{b_1}} = \frac{n_{b_2} \times R}{v_{b_2}}$$

$$\Rightarrow \frac{5}{400(4+x)} = \frac{3}{300R(3-x)}$$

$$\Rightarrow 5(3 - x) = 4 + 4x$$

$$\Rightarrow x = \frac{11}{9}$$

$$v = 1 + x = 1 + \frac{11}{9} = \left(\frac{20}{9}\right) = 2.22$$

12. Liquids A and B form ideal solution over the entire range of composition. At temperature T, equimolar binary solution of liquids A and B has vapour pressure 45 Torr. At the same temperature, a new solution of A and B having mole fractions x_A and x_B, respectively, has vapour pressure of 22.5 Torr. The value of x_A/x_B in the new solution is____.

(given that the vapour pressure of pure liquid A is 20 Torr at temperature T)

Ans. (19)

Sol. $45 = P_A^o \times \frac{1}{2} + P_B^o \times \frac{1}{2}$

$P_A^o + P_B^o = 90$ .....(1)

given $P_A^o = 20$ torr

$P_B^o = 70$ torr

$\Rightarrow$ 22.5 torr = 20 x_A + 70 (1 – x_A)

= 70 – 50 x_A

$$x_A = \left(\frac{70-22.5}{50}\right) = 0.95$$

$x_B = 0.05$

So $\frac{x_A}{x_B} = \frac{0.95}{0.05} = 19$

CatalyseR

13. The solubility of a salt of weak acid(AB) at pH 3 is $Y \times 10^{-3}$ mol L^{-1}. The value of Y is___. (Given that the value of solubility product of AB (K_{sp}) = 2×10^{-10} and the value of ionization constant of HB(K_a) = 1×10^{-8})

Ans. (4.47)

Sol. $S = \sqrt{K_{sp}\left(\frac{[H^+]}{K_a}+1\right)} = \sqrt{2\times10^{-10}\left(\frac{10^{-3}}{10^{-8}}+1\right)} \simeq \sqrt{2\times10^{-5}} = 4.47 \times 10^{-3}$ M

14.

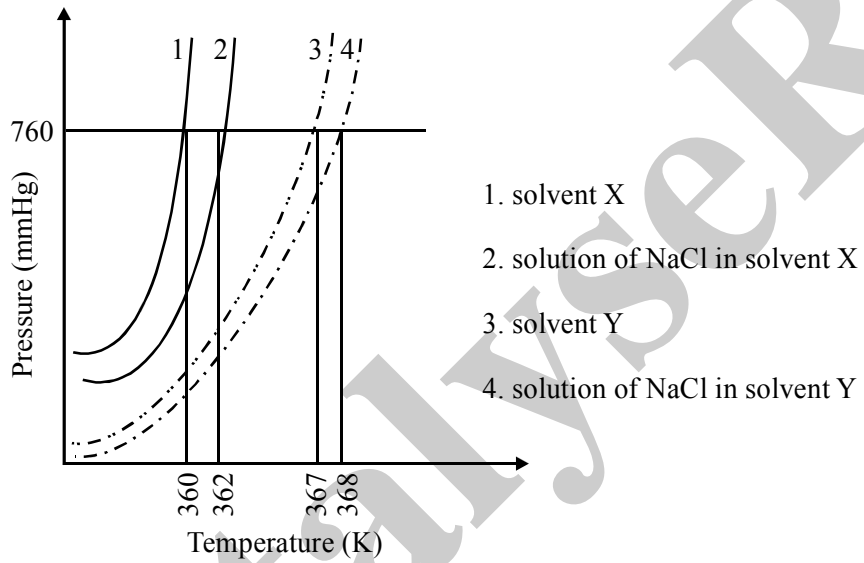

The plot given below shows P–T curves (where P is the pressure and T is the temperature) for two solvents X and Y and isomolal solutions of NaCl in these solvents. NaCl completely dissociates in both the solvents.

On addition of equal number of moles a non-volatile solute S in equal amount (in kg) of these solvents, the elevation of boiling point of solvent X is three times that of solvent Y. Solute S is known to undergo dimerization in these solvents. If the degree of dimerization is 0.7 in solvent Y, the degree of dimerization in solvent X is ___.

Ans. (0.05)

From graph

For solvent X' $\Delta T_{bx} = 2$

$\Delta T_{bx} = m_{NaCl} \times K_{b(x)}$ .....(1)

For solvent 'Y' $\Delta T_{by} = 1$

$\Delta T_{b(y)} = m_{NaCl} \times K_{b(y)}$ .....(2)

Equation (1)/(2)

$\Rightarrow \frac{K_{b(x)}}{K_{b(y)}} = 2$

For solute S

CatalyseR

$$\underset{1-\alpha}{2(S)} \rightarrow \underset{\alpha/2}{S_2}$$

$i = (1 - \alpha/2)$

$$\Delta T_{b(x)(s)} = \left(1-\frac{\alpha_1}{2}\right)K_{b(x)}$$

$$\Delta T_{b(y)(s)} = \left(1-\frac{\alpha_2}{2}\right)K_{b(y)}$$

Given $\Delta T_{b(x)(s)} = 3\Delta T_{b(y)(s)}$

$$\left(1-\frac{\alpha_1}{2}\right) K_{b(x)} = 3 \times \left(1-\frac{\alpha_2}{2}\right) \times k_{b(y)}$$

$$2\left(1-\frac{\alpha_1}{2}\right) = 3\left(1-\frac{\alpha_2}{2}\right)$$

$\alpha_2 = 0.7$

so $\alpha_1 = 0.05$

Paragraph "X"

Treatment of benzene with CO/HCl in the presence of anhydrous $AlCl_3$/CuCl followed by reaction with Ac_2O/NaOAc gives compound X as the major product. Compound X upon reaction with Br_2/Na_2CO_3, followed by heating at 473 K with moist KOH furnishes Y as the major product. Reaction of X with H_2/Pd-C, followed by H_3PO_4 treatment gives Z as the major product.

(There are two questions based on PARAGRAPH "X", the question given below is one of them)

15. The compound Y is :-

(A) 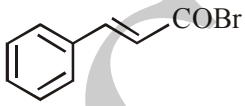

(B) 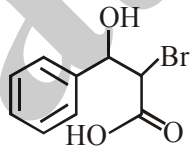

(C) 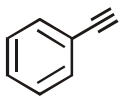

(D) 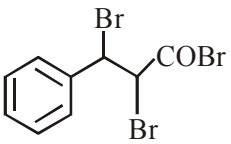

Ans. (C)

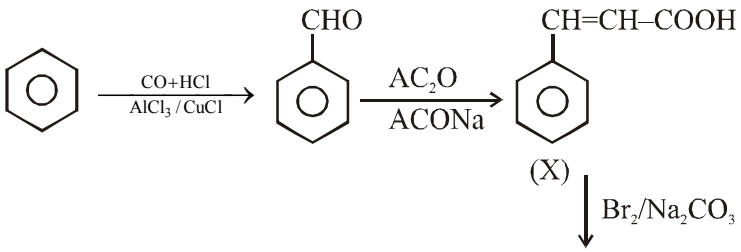

CatalyseR

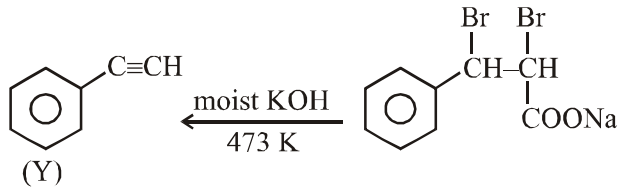

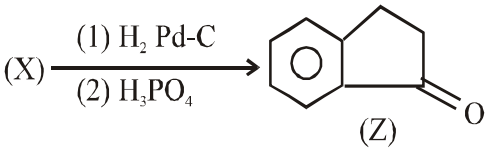

Paragraph "X"

Treatment of benzene with CO/HCl in the presence of anhydrous $AlCl_3$/CuCl followed by reaction with Ac_2O/NaOAc gives compound X as the major product. Compound X upon reaction with Br_2/Na_2CO_3, followed by heating at 473 K with moist KOH furnishes Y as the major product. Reaction of X with H_2/Pd-C, followed by H_3PO_4 treatment gives Z as the major product.

(There are two question based on PARAGARAPH "X", the question given below is one of them)

16. The compound Z is :-

(A) 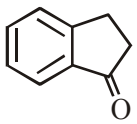

(B) 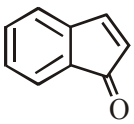

(C) 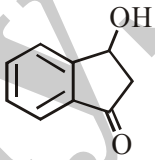

(D) 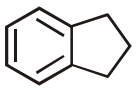

Ans. (A)

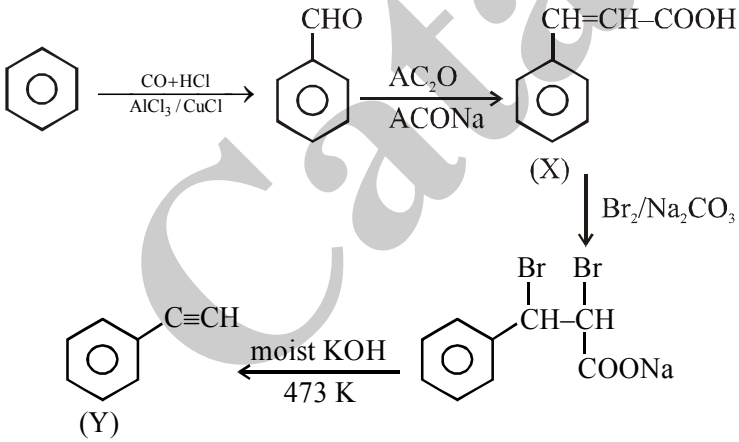

CatalyseR

Paragraph "A"

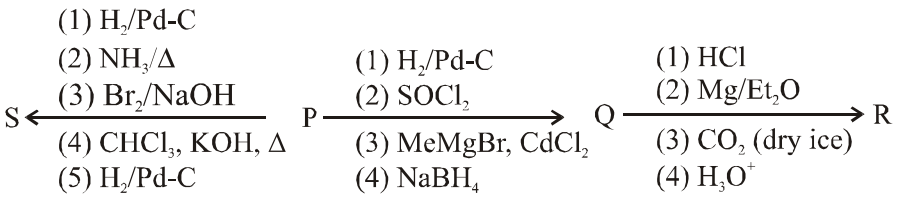

An organic acid P ($C_{11}H_{12}O_2$) can easily be oxidized to a dibasic acid which reacts with ethyleneglycol to produce a polymer dacron. Upon ozonolysis, **P** gives an aliphatic ketone as one of the products. **P** undergoes the following reaction sequences to furnish **R** via **Q.** The compound **P** also undergoes another set of reactions to produce **S.**

(There are two questions based on PARAGRAPH "A", the question given below is one of them)

17. The compound **R** is

(A) 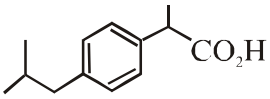

(B) 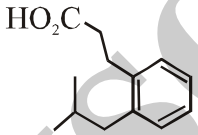

(C) 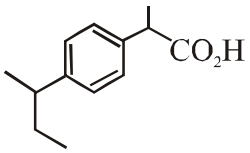

(D) 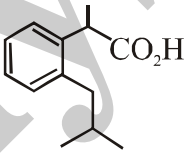

Ans. (A)

Paragraph "A"

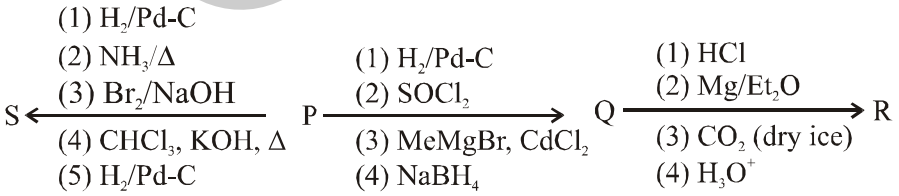

An organic acid P ($C_{11}H_{12}O_2$) can easily be oxidized to a dibasic acid which reacts with ethyleneglycol to produce a polymer dacron. Upon ozonolysis, P gives an aliphatic ketone as one of the products. P undergoes the following reaction sequences to furnish R via Q. The compound P also undergoes another set of reactions to produce S.

(There are two questions based on PARAGRAPH "A", the question given below is one of them)

CatalyseR

18. The compound **S** is

(A) 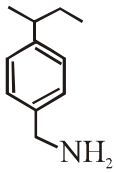

(B) 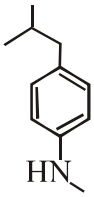

(C) 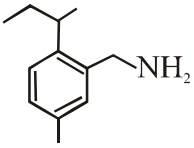

(D) 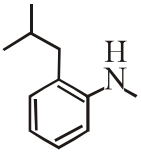

Ans. (B)

Solution 17 & 18.

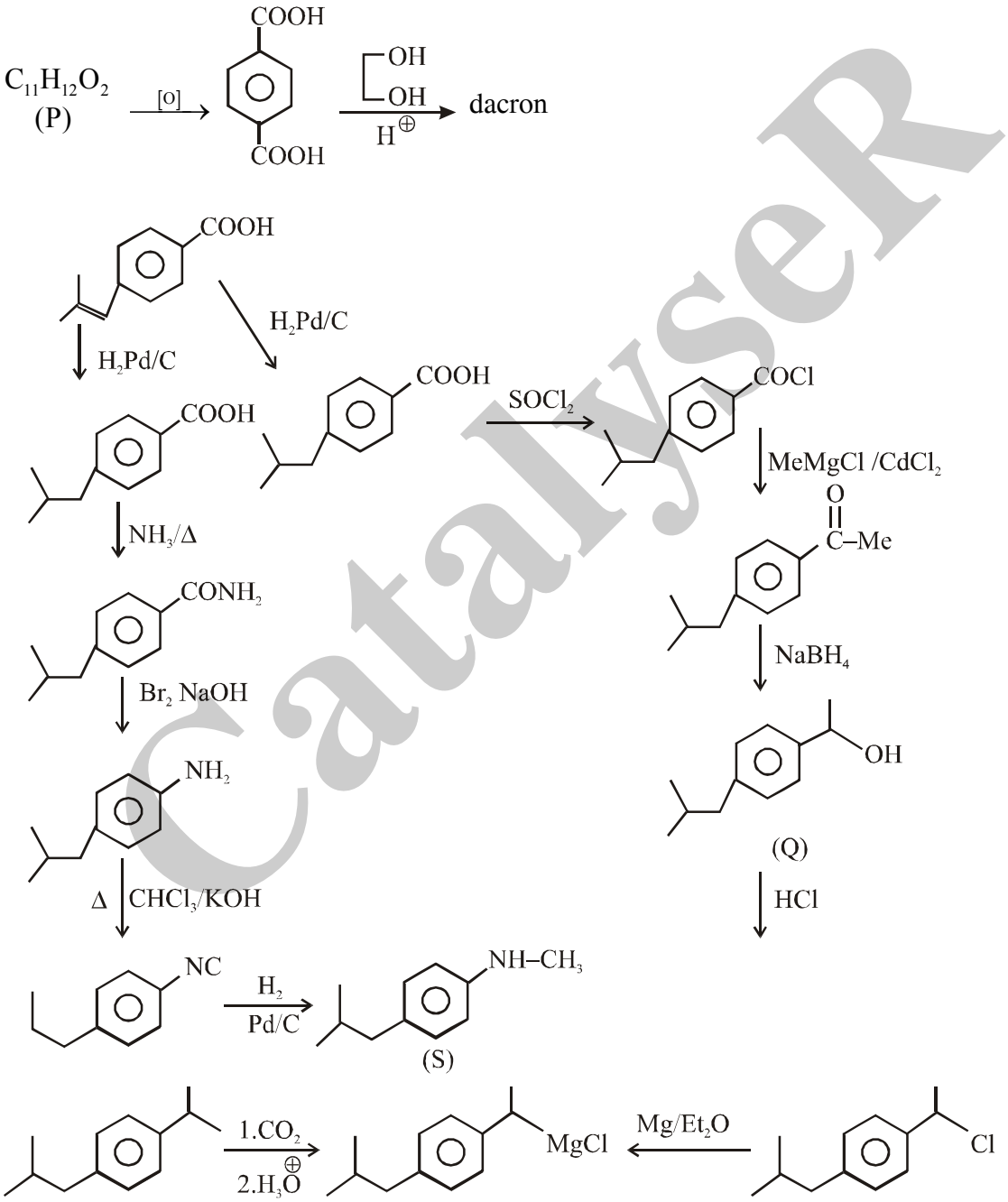

CatalyseR

PART-III : MATHEMATICS

SECTION-1

1. For a non-zero complex number z, let arg(z) denotes the principal argument with $-\pi < \arg(z) \le \pi$. Then, which of the following statement(s) is (are) **FALSE** ?

(A) $\arg(-1 - i) = \frac{\pi}{4}$, where $i = \sqrt{-1}$

(B) The function $f : \mathbb{R} \to (-\pi, \pi]$, defined by $f(t) = \arg(-1 + it)$ for all $t \in \mathbb{R}$, is continuous at all points of $\mathbb{R}$, where $i = \sqrt{-1}$

(C) For any two non-zero complex numbers z_1 and z_2, $\arg\left(\frac{z_1}{z_2}\right) - \arg(z_1) + \arg(z_2)$ is an integer multiple of 2π

(D) For any three given distinct complex numbers z_1, z_2 and z_3, the locus of the point z satisfying the condition

$$\arg\left(\frac{(z-z_1)(z_2-z_3)}{(z-z_3)(z_2-z_1)}\right) = \pi, \text{ lies on a straight line}$$

Ans. (A,B,D)

Sol. (A) $\arg(-1 - i) = -\frac{3\pi}{4}$,

(B) $f(t) = \arg(-1 + it) = \begin{cases} \pi - \tan^{-1}(t), & t \ge 0 \\ -\pi + \tan^{-1}(t), & t < 0 \end{cases}$

Discontinuous at t = 0.

(C) $\arg\left(\frac{z_1}{z_2}\right) - \arg(z_1) + \arg(z_2)$

$= \arg z_1 - \arg(z_2) + 2n\pi - \arg(z_1) + \arg(z_2) = 2n\pi.$

(D) $\arg\left(\frac{(z-z_1)(z_2-z_3)}{(z-z_3)(z_2-z_1)}\right) = \pi$

CatalyseR

$\Rightarrow \quad \dfrac{(z-z_1)(z_2-z_3)}{(z-z_3)(z_2-z_1)}$ is real.

$\Rightarrow$ z, z_1, z_2, z_3 are concyclic.

2.

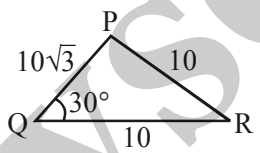

In a triangle PQR, let $\angle PQR = 30°$ and the sides PQ and QR have lengths $10\sqrt{3}$ and 10, respectively. Then, which of the following statement(s) is (are) TRUE ?

(A) $\angle QPR = 45°$

(B) The area of the triangle PQR is $25\sqrt{3}$ and $\angle QRP = 120°$

(C) The radius of the incircle of the triangle PQR is $10\sqrt{3}-15$

(D) The area of the circumcircle of the triangle PQR is 100π.

Ans. (B,C,D)

Sol. $\cos 30° = \dfrac{(10\sqrt{3})^2 + (10)^2 - (PR)^2}{2\times 10\sqrt{3}\times 10}$

$\Rightarrow$ PR = 10

$\because$ QR = PR $\Rightarrow$ $\angle PQR = \angle QPR$

$\angle QPR = 30°$

(B) area of Δ PQR $= \dfrac{1}{2}\times 10\sqrt{3}\times 10\times \sin 30° = \dfrac{1}{2}\times 10\times 10\sqrt{3}\times \dfrac{1}{2}$

$= 25\sqrt{3}$

$\angle QRP = 180° - (30° + 30°) = 120°$

(C) $r = \dfrac{\Delta}{S} = \dfrac{25\sqrt{3}}{\left(\dfrac{10+10+10\sqrt{3}}{2}\right)} = \dfrac{25\sqrt{3}}{10+5\sqrt{3}}$

$= 5\sqrt{3}.(2-\sqrt{3}) = 10\sqrt{3}-15$

(D) $R = \dfrac{a}{2\sin A} = \dfrac{10}{2\sin 30°} = 10$

$\therefore$ Area $= \pi R^2 = 100\pi$

CatalyseR

3. Let $P_1 : 2x + y - z = 3$ and $P_2 : x + 2y + z = 2$ be two planes. Then, which of the following statement(s) is (are) TRUE ?

(A) The line of intersection of P_1 and P_2 has direction ratios 1, 2, –1

(B) The line $\frac{3x-4}{9} = \frac{1-3y}{9} = \frac{z}{3}$ is perpendicular to the line of intersection of P_1 and P_2

(C) The acute angle between P_1 and P_2 is 60°

(D) If P_3 is the plane passing through the point (4, 2, –2) and perpendicular to the line of intersection of P_1 and P_2, then the distance of the point (2, 1, 1) from the plane P_2 is $\frac{2}{\sqrt{3}}$

Ans. (C,D)

Sol. D.C. of line of intersection (a, b, c)

$\Rightarrow$ $2a + b - c = 0$

$a + 2b + c = 0$

$$\frac{a}{1+2} = \frac{b}{-1-2} = \frac{c}{4-1}$$

$\therefore$ D.C. is (1, –1, 1)

(B) $\frac{3x-4}{9} = \frac{1-3y}{9} = \frac{z}{3}$

$\Rightarrow$ $\frac{x-4/3}{3} = \frac{y-1/3}{-3} = \frac{z}{3}$

$\Rightarrow$ lines are parallel.

(C) Acute angle between P_1 and P_2 = $\cos^{-1}\left(\frac{2\times1+1\times2-1\times1}{\sqrt{6}\sqrt{6}}\right)$

$= \cos^{-1}\left(\frac{3}{6}\right) = \cos^{-1}\left(\frac{1}{2}\right) = 60°$

(D) Plane is given by $(x - 4) - (y - 2) + (z + 2) = 0$

$\Rightarrow$ $x - y + z = 0$

Distance of (2, 1, 1) from plane = $\frac{2-1+1}{\sqrt{3}} = \frac{2}{\sqrt{3}}$

4. For every twice differentiable function $f : \mathbb{R} \to [-2, 2]$ with $(f(0))^2 + (f'(0))^2 = 85$, which of the following statement(s) is (are) TRUE ?

(A) There exist r, s $\in \mathbb{R}$, where r < s, such that f is one-one on the open interval (r, s)

(B) There exists $x_0 \in (-4, 0)$ such that $|f'(x_0)| \le 1$

(C) $\lim_{x\to\infty} f(x) = 1$

(D) There exists $\alpha \in (-4, 4)$ such that $f(\alpha) + f''(\alpha) = 0$ and $f'(\alpha) \ne 0$

CatalyseR

Ans. **(A,B,D)**

Sol. $f(x)$ can't be constant throughout the domain. Hence we can find $x \in (r, s)$ such that $f(x)$ is one-one option (A) is true.

Option (B) : $\left|f'(x_0)\right| = \left|\dfrac{f(0)-f(-4)}{4}\right| \le 1$ (LMVT)

Option (C) : $f(x) = \sin\left(\sqrt{85}x\right)$ satisfies given condition

but $\lim\limits_{x\to\infty} \sin\left(\sqrt{85}\right)$ D.N.E.

$\Rightarrow$ Incorrect

Option (D) : $g(x) = f^2(x) + (f'(x))^2$

$|f'(x_1) \le 1$ (by LMVT)

$|f(x_1)| \le 2$ (given)

$\Rightarrow$ $g(x_1) \le 5$ $\exists x_1 \in (-4, 0)$

Similarly $g(x_2) \le 5$ $\exists x_2 \in (0, 4)$

$g(0) = 85$ $\Rightarrow$ $g(x)$ has maxima in (x_1, x_2) say at α.

$g'(\alpha) = 0$ & $g(\alpha) \ge 85$

$2f'(\alpha)\,(f(\alpha) + f''(\alpha)) = 0$

If $f'(\alpha) = 0$ $\Rightarrow$ $g(\alpha) = f^2(\alpha) \ge 85$ Not possible

$\Rightarrow$ $f(\alpha) + f''(\alpha) = 0$ $\exists \alpha \in (x_1, x_2) \in (-4, 4)$

option (D) correct.

5. Let $f : \mathbb{R} \to \mathbb{R}$ and $g : \mathbb{R} \to \mathbb{R}$ be two non-constant differentiable functions. If $f'(x) = (e^{(f(x)-g(x))})g'(x)$ for all $x \in \mathbb{R}$, and $f(1) = g(2) = 1$, then which of the following statement(s) is (are) TRUE ?

(A) $f(2) < 1 - \log_e 2$

(B) $f(2) > 1 - \log_e 2$

(C) $g(1) > 1 - \log_e 2$

(D) $g(1) < 1 - \log_e 2$

Ans. **(B,C)**

Sol. $f'(x) = e^{(f(x)-g(x))}\, g'(x)\ \forall\ x \in \mathbb{R}$

$\Rightarrow$ $e^{-f(x)}.\, f'(x) - e^{-g(x)} g'(x) = 0$

$\Rightarrow$ $\int\left(e^{-f(x)} f'(x) - e^{-g(x)}.g'(x)\right)dx = C$

$\Rightarrow$ $-e^{-f(x)} + e^{-g(x)} = C$

$\Rightarrow$ $-e^{-f(1)} + e^{-g(1)} = -e^{-f(2)} + e^{-g(2)}$

CatalyseR

$\Rightarrow \quad -\frac{1}{e}+e^{-g(1)}=-e^{-f(2)}+\frac{1}{e}$

$\Rightarrow \quad e^{-f(2)}+e^{-g(1)}=\frac{2}{e}$

$\therefore \quad e^{-f(2)}<\frac{2}{e}$ and $e^{-g(1)}<\frac{2}{e}$

$\Rightarrow$ $-f(2) < \ln 2 - 1$ and $-g(1) < \ln 2 - 1$

$\Rightarrow$ $f(2) > 1 - \ln 2$ and $g(1) > 1 - \ln 2$

6. Let $f : [0, \infty) \to \mathbb{R}$ be a continuous function such that $f(x)=1-2x+\int_0^x e^{x-t} f(t)dt$ for all $x \in [0, \infty)$. Then, which of the following statement(s) is (are) TRUE ?

(A) The curve $y = f(x)$ passes through the point (1, 2)

(B) The curve $y = f(x)$ passes through the point (2, –1)

(C) The area of the region $\{(x, y) \in [0, 1] \times \mathbb{R} : f(x) \le y \le \sqrt{1-x^2}\}$ is $\frac{\pi-2}{4}$

(D) The area of the region $\{(x, y) \in [0, 1] \times \mathbb{R} : f(x) \le y \le \sqrt{1-x^2}\}$ is $\frac{\pi-1}{4}$

Ans. (B,C)

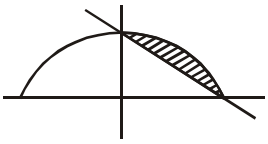

Sol. $f(x) = 1-2x+\int_0^x e^{x-t} f(t)dt$

$\Rightarrow \quad e^{-x} f(x)=e^{-x}(1-2x)+\int_0^x e^{-t} f(t)dt$

Differentiate w.r.t. x.

$-e^{-x} f(x)+e^{-x} f'(x)=-e^{-x}(1-2x)+e^{-x}(-2)+e^{-x} f(x)$

$\Rightarrow$ $-f(x) + f'(x) = -(1 - 2x) - 2 + f(x)$.

$\Rightarrow$ $f'(x) - 2f(x) = 2x - 3$

Integrating factor $= e^{-2x}$.

$f(x).e^{-2x} = \int e^{-2x}(2x-3)dx$

$=(2x-3)\int e^{-2x}dx-\int\left((2)\int e^{-2x}dx\right)dx$

$=\frac{(2x-3)e^{-2x}}{-2}-\frac{e^{-2x}}{2}+c$

$f(x)=\frac{2x-3}{-2}-\frac{1}{2}+ce^{2x}$

$f(0) = \frac{3}{2} - \frac{1}{2} + c = 1 \Rightarrow c = 0$

$\therefore \quad f(x) = 1 - x$

Area $= \frac{\pi}{4} - \frac{1}{2} = \frac{\pi - 2}{4}$

SECTION-2

7. The value of $\left((\log_2 9)^2\right)^{\frac{1}{\log_2(\log_2 9)}} \times \left(\sqrt{7}\right)^{\frac{1}{\log_4 7}}$ is ——

Ans. (8)

Sol. $\log_2 9^{\frac{2}{\log_2(\log_2 9)}} \times 7^{\frac{1/2}{\log_4 7}}$

$= \left(\log_2 9\right)^{2\log^2_{\log_2 9}} \times 7^{\frac{1}{2}\log_7 4}$

$= 4 \times 2 = 8$

8. The number of 5 digit numbers which are divisible by 4, with digits from the set {1, 2, 3, 4, 5} and the repetition of digits is allowed, is ——

Ans. (625)

Sol. Option for last two digits are (12), (24), (32), (44) are (52).

$\therefore$ Total No. of digits

$= 5 \times 5 \times 5 \times 5 = 625$

9. Let X be the set consisting of the first 2018 terms of the arithmetic progression 1, 6, 11, ... , and Y be the set consisting of the first 2018 terms of the arithmetic progression 9, 16, 23, ... Then, the number of elements in the set $X \cup Y$ is ——

Ans. (3748)

Sol. X : 1, 6, 11, ..., 10086

Y : 9, 16, 23, ..., 14128

$X \cap Y$: 16, 51, 86, ...

Let $m = n(X \cap Y)$

$\therefore \quad 16 + (m - 1) \times 35 \leq 10086$

$\Rightarrow \quad m \leq 288.71$

$\Rightarrow \quad m = 288$

$\therefore \quad n(X \cup Y) = n(X) + n(Y) - n(X \cap Y)$

$= 2018 + 2018 - 288 = 3748$

CatalyseR

10. The number of real solutions of the equation

$$\sin^{-1}\left(\sum_{i=1}^{\infty} x^{i+1} - x\sum_{i=1}^{\infty}\left(\frac{x}{2}\right)^{i}\right) = \frac{\pi}{2} - \cos^{-1}\left(\sum_{i=1}^{\infty}\left(-\frac{x}{2}\right)^{i} - \sum_{i=1}^{\infty}(-x)^{i}\right)$$

lying in the interval $\left(-\frac{1}{2}, \frac{1}{2}\right)$ is ——

(Here, the inverse trigonometric functions $\sin^{-1}x$ and $\cos^{-1}x$ assume value in $\left[-\frac{\pi}{2}, \frac{\pi}{2}\right]$ and $[0, \pi]$, respectively.)

Ans. **(2)**

Sol. $\sum_{i=1}^{\infty} x^{i+1} = \frac{x^2}{1-x}$

$$\sum_{i=1}^{\infty}\left(\frac{x}{2}\right)^{i} = \frac{x}{2-x}$$

$$\sum_{i=1}^{\infty}\left(-\frac{x}{2}\right)^{i} = \frac{-x}{2+x}$$

$$\sum_{i=1}^{\infty}(-x)^{i} = \frac{-x}{1+x}$$

To have real solutions

$$\sum_{i=1}^{\infty} x^{i+1} - x\sum_{i=1}^{\infty}\left(\frac{x}{2}\right)^{i} = \sum_{i=1}^{\infty}\left(\frac{-x}{2}\right)^{i} - \sum_{i=1}^{\infty}(-x)^{i}$$

$$\frac{x^2}{1-x} - \frac{x^2}{2-x} = \frac{-x}{2+x} + \frac{x}{1+x}$$

$x(x^3 + 2x^2 + 5x - 2) = 0$

$\therefore$ $x = 0$ and let $f(x) = x^3 + 2x^2 + 5x - 2$

$$f\left(\frac{1}{2}\right).f\left(-\frac{1}{2}\right) < 0$$

Hence two solutions exist

11. For each positive integer n, let

$$y_n = \frac{1}{n}(n+1)(n+2)...(n+n)^{1/n}$$

For $x \in \mathbb{R}$, let [x] be the greatest integer less than or equal to x. If $\lim_{n\to\infty} y_n = L$, then the value of [L] is ——

CatalyseR

Ans. (1)

Sol. $y_n = \left\{\left(1+\frac{1}{n}\right)\left(1+\frac{2}{n}\right).....\left(1+\frac{n}{n}\right)\right\}^{\frac{1}{n}}$

$y_n = \prod_{r=1}^{n}\left(1+\frac{r}{n}\right)^{1/n}$

$\log y_n = \frac{1}{n}\sum_{r=1}^{n}\ell n\left(1+\frac{r}{n}\right)$

$\Rightarrow \lim_{n\to\infty}\log y_n = \lim_{x\to\infty}\sum_{r=1}^{n}\frac{1}{n}\ell n\left(1+\frac{r}{n}\right)$

$\Rightarrow \log L = \int_0^1 \ell n(1+x)dx$

$\Rightarrow \log L = \log\frac{4}{e}$

$\Rightarrow L = \frac{4}{e}$

$\Rightarrow [L] = 1$

12. Let $\vec{a}$ and $\vec{b}$ be two unit vectors such that $\vec{a}.\vec{b} = 0$. For some x, y $\in \mathbb{R}$, let $\vec{c} = x\vec{a} + y\vec{b} + (\vec{a}\times\vec{b})$. If $|\vec{c}| = 2$ and the vector $\vec{c}$ is inclined at the same angle α to both $\vec{a}$ and $\vec{b}$, then the value of $8\cos^2\alpha$ is ——

Ans. (3)

Sol. $\vec{c} = x\vec{a} + y\vec{b} + \vec{a}\times\vec{b}$

$\vec{c}.\vec{a} = x$ and $x = 2\cos\alpha$

$\vec{c}.\vec{b} = y$ and $y = 2\cos\alpha$

Also, $|\vec{a}\times\vec{b}| = 1$

$\therefore \quad \vec{c} = 2\cos(\vec{a}+\vec{b}) + \vec{a}\times\vec{b}$

$\vec{c}^2 = 4\cos^2\alpha(\vec{a}+\vec{b})^2 + (\vec{a}\times\vec{b})^2 + 2\cos\alpha(\vec{a}+\vec{b}).(\vec{a}\times\vec{b})$

$4 = 8\cos^2\alpha + 1$

$8\cos^2\alpha = 3$

13. Let a, b, c be three non-zero real numbers such that the equation

$$\sqrt{3}a\cos x + 2b\sin x = c, \quad x \in \left[-\frac{\pi}{2}, \frac{\pi}{2}\right]$$

has two distinct real roots α and β with $\alpha + \beta = \frac{\pi}{3}$. Then the value of $\frac{b}{a}$ is ——

CatalyseR

Ans. (0.5)

Sol. $\sqrt{3}\cos x + \frac{2b}{a}\sin x = \frac{c}{a}$

Now, $\sqrt{3}\cos\alpha + \frac{2b}{a}\sin\alpha = \frac{c}{a}$ ..... (1)

$\sqrt{3}\cos\beta + \frac{2b}{a}\sin\beta = \frac{c}{a}$ ..... (2)

$\sqrt{3}[\cos\alpha - \cos\beta] + \frac{2b}{a}(\sin\alpha - \sin\beta) = 0$

$\sqrt{3}\left[-2\sin\left(\frac{\alpha+\beta}{2}\right)\sin\left(\frac{\alpha-\beta}{2}\right)\right] + \frac{2b}{a}\left[2\cos\left(\frac{\alpha+\beta}{2}\right)\sin\left(\frac{\alpha-\beta}{2}\right)\right] = 0$

$-\sqrt{3} + 2\sqrt{3}.\frac{b}{a} = 0$

$\frac{b}{a} = \frac{1}{2} = 0.5$

14.

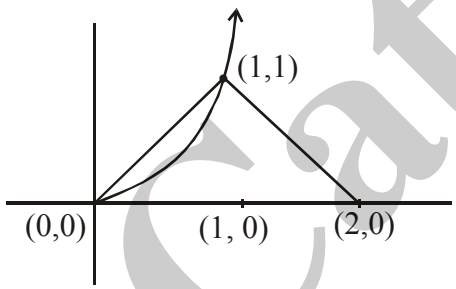

A farmer F_1 has a land in the shape of a triangle with vertices at P(0, 0), Q(1, 1) and R(2, 0). From this land, a neighbouring farmer F_2 takes away the region which lies between the side PQ and a curve of the form $y = x^n (n > 1)$. If the area of the region taken away by the farmer F_2 is exactly 30% of the area of ΔPQR, then the value of n is ——

Ans. (4)

Sol.

Area = $\int_0^1 (x - x^n)dx = \frac{3}{10}$

$\left[\frac{x^2}{2} - \frac{x^{n+1}}{n+1}\right]_0^1 = \frac{3}{10}$

$\frac{1}{2} - \frac{1}{n+1} = \frac{3}{10}$ $\therefore$ n + 1 = 5

$\Rightarrow$ n = 4

CatalyseR

SECTION-3

Paragraph "X"

Let S be the circle in the xy-plane defined by the equation $x^2 + y^2 = 4$.

(*There are two question based on Paragraph "X", the question given below is one of them*)

15.

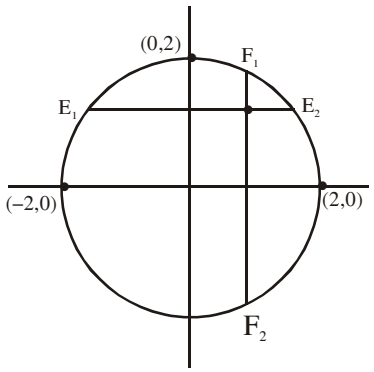

Let E_1E_2 and F_1F_2 be the chord of S passing through the point $P_0(1, 1)$ and parallel to the x-axis and the y-axis, respectively. Let G_1G_2 be the chord of S passing through P_0 and having slop –1. Let the tangents to S at E_1 and E_2 meet at E_3, the tangents of S at F_1 and F_2 meet at F_3, and the tangents to S at G_1 and G_2 meet at G_3. Then, the points E_3, F_3 and G_3 lie on the curve

(A) $x + y = 4$ (B) $(x - 4)^2 + (y - 4)^2 = 16$

(C) $(x - 4)(y - 4) = 4$ (D) $xy = 4$

Ans. (A)

Sol.

co-ordinates of E_1 and E_2 are obtained by solving $y = 1$ and $x^2 + y^2 = 4$

$\therefore \quad E_1\left(-\sqrt{3},1\right)$ and $E_2\left(\sqrt{3},1\right)$

co-ordinates of F_1 and F_2 are obtained by solving

$x = 1$ and $x^2 + y^2 = 4$

$F_1\left(1,\sqrt{3}\right)$ and $F_2\left(1,-\sqrt{3}\right)$

Tangent at E_1 : $-\sqrt{3}x + y = 4$

Tangent at E_2 : $\sqrt{3}x + y = 4$

$\therefore \quad E_3(0, 4)$

Tangent at F_1 : $x + \sqrt{3}y = 4$

Tangent at F_2 : $x - \sqrt{3}y = 4$

$\therefore \quad F_3(4, 0)$

and similarly $G_3(2, 2)$

(0, 4), (4, 0) and (2, 2) lies on $x + y = 4$

CatalyseR

PARAGRAPH "X"

Let S be the circle in the xy-plane defined by the equation $x^2 + y^2 = 4$

(*There are two questions based on Paragraph "X", the question given below is one of them*)

16.

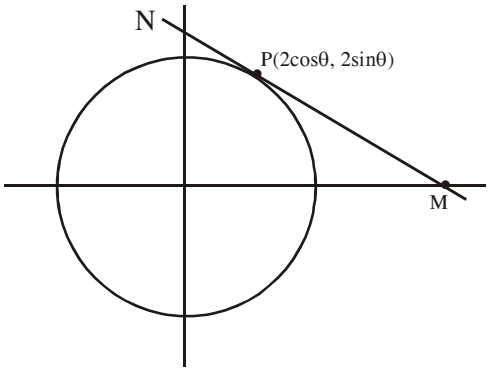

Let P be a point on the circle S with both coordinates being positive. Let the tangent to S at P intersect the coordinate axes at the points M and N. Then, the mid-point of the line segment MN must lie on the curve -

(A) $(x + y)^2 = 3xy$ (B) $x^{2/3} + y^{2/3} = 2^{4/3}$

(C) $x^2 + y^2 = 2xy$ (D) $x^2 + y^2 = x^2y^2$

Ans. (D)

Sol.

Tangent at $P(2\cos\theta, 2\sin\theta)$ is $x\cos\theta + y\sin\theta = 2$

$M(2\sec\theta, 0)$ and $N(0, 2\operatorname{cosec}\theta)$

Let midpoint be (h, k)

$h = \sec\theta, \quad k = \operatorname{cosec}\theta$

$$\frac{1}{h^2} + \frac{1}{k^2} = 1$$

$$\frac{1}{x^2} + \frac{1}{y^2} = 1$$

PARAGRAPH "A"

There are five students S_1, S_2, S_4 and S_5 in a music class and for them there are five sets R_1, R_2, R_3, R_4 and R_5 arranged in a row, where initially the seat R_i is allotted to the student S_i, i = 1, 2, 3, 4, 5. But, on the examination day, the five students are randomly allotted the five seats.

(*There are two questions based on Paragraph "A". the question given below is one of them*)

17. The probability that, on the examination day, the student S_1 gets the previously allotted seat R_1 and **NONE** of the remaining students gets the seat previously allotted to him/her is -

(A) $\frac{3}{40}$ (B) $\frac{1}{8}$ (C) $\frac{7}{40}$ (D) $\frac{1}{5}$

Ans. (A)

CatalyseR

Sol. Required probability = $\dfrac{4!\left(\dfrac{1}{2!}-\dfrac{1}{3!}+\dfrac{1}{4!}\right)}{5!} = \dfrac{9}{120} = \dfrac{3}{40}$

PARAGRAPH "A"

There are five students S_1, S_2, S_3, S_4 and S_5 in a music class and for them there are five seats R_1, R_2, R_3, R_4 and R_5 arranged in a row, where initially the seat R_i is allotted to the student S_i, i = 1, 2, 3, 4, 5. But, on the examination day, the five students are randomly allotted the five seats.

(*There are two questions based on Paragraph "A", the question given below is one of them*)

18. For i = 1, 2, 3, 4, let T_i denote the event that the students S_i and S_{i+1} do **NOT** sit adjacent to each other on the day of the examination. Then the probability of the event $T_1 \cap T_2 \cap T_3 \cap T_4$ is-

(A) $\dfrac{1}{15}$ (B) $\dfrac{1}{10}$ (C) $\dfrac{7}{60}$ (D) $\dfrac{1}{5}$

Ans. **(C)**

Sol. $n(T_1 \cap T_2 \cap T_3 \cap T_4)$ = Total – $n\left(\overline{T}_1 \cup \overline{T}_2 \cup \overline{T}_3 \cup \overline{T}_4\right)$

$= 5! - \left({}^4C_1 4!2! - \left({}^3C_1.3!2! + {}^3C_1 3!2!2!\right) + \left({}^2C_1 2!2! + {}^4C_1.2.2!\right) - 2\right)$

$= 14$

Probability $= \dfrac{14}{5!} = \dfrac{7}{60}$

CatalyseR